SEEDLING
THE WORLD SCHOOL

Term III 2019-20

Consolidated Worksheet no . 1 **MATHEMATICS** **Total Marks 15**

Name: _____Grade: I Roll No:_____ Date: _____

1. 8 more than 13 = ... [1]

2. 2 less than 7 = ... [1]

3. 2 cm = ... mm [1]

4. 5 times 3 = ... [1]

5.

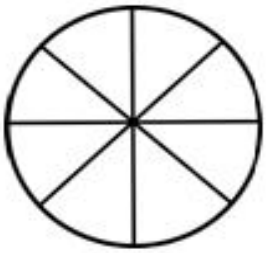

Shade the given fraction of the shape. [1]

$\frac{5}{8}$ =

6.

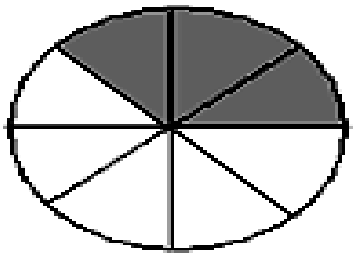

Write fraction of the shaded part. [1]

= _____

7.

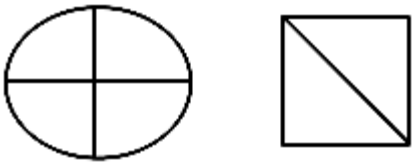

Circle the shape which is split into Quarter. [1]

8. 36 is even or odd ? ..... [1]

9. $\frac{1}{2}$ is = ... (Quarter / Half) [1]

10.

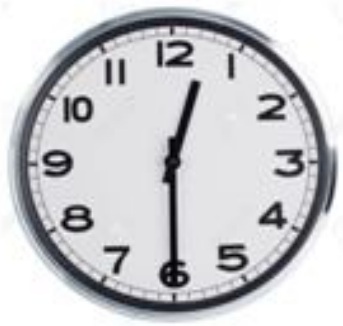

Tell the time shown by the given clock in Half past or O'clock. [1]

.....

11. 7 + 7 + 7 = ... [1]

12.

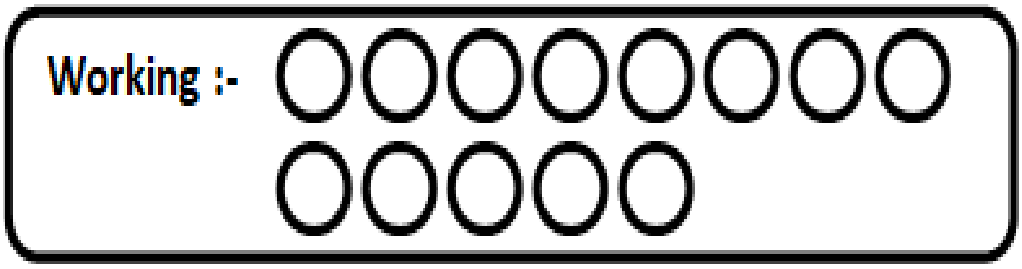

I had 13 Bars of chocolates. I want to pack them in boxes. [2]

If each box has 4 chocolate bars.How many boxes will I need ?

How many chocolates will be left behind ?

Number of boxes I will need = ...

Number of chocolates left = ...

13.

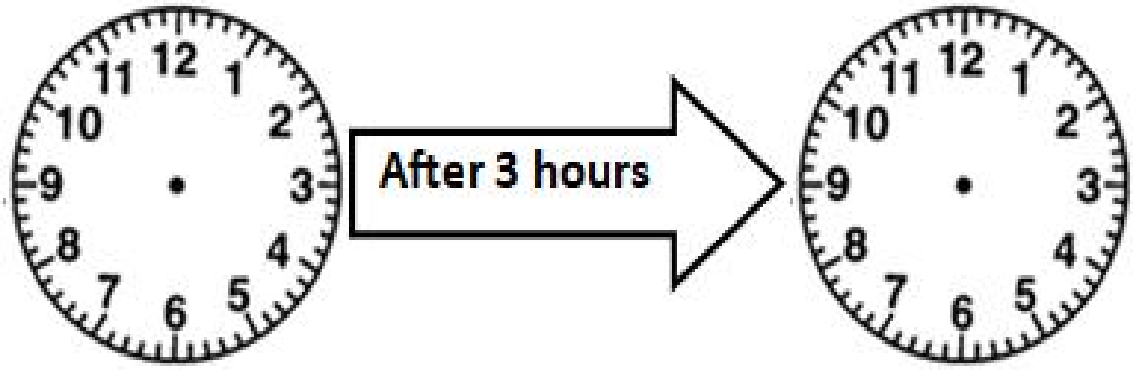

Show the given time. **[2]**

4 O'clock

.....

SEEDLING
THE WORLD SCHOOL

Term III 2019-20

Consolidated Worksheet no . 2 **MATHEMATICS** **Total Marks 15**

Name: _____Grade: I Roll No:_____ Date: _____

1.

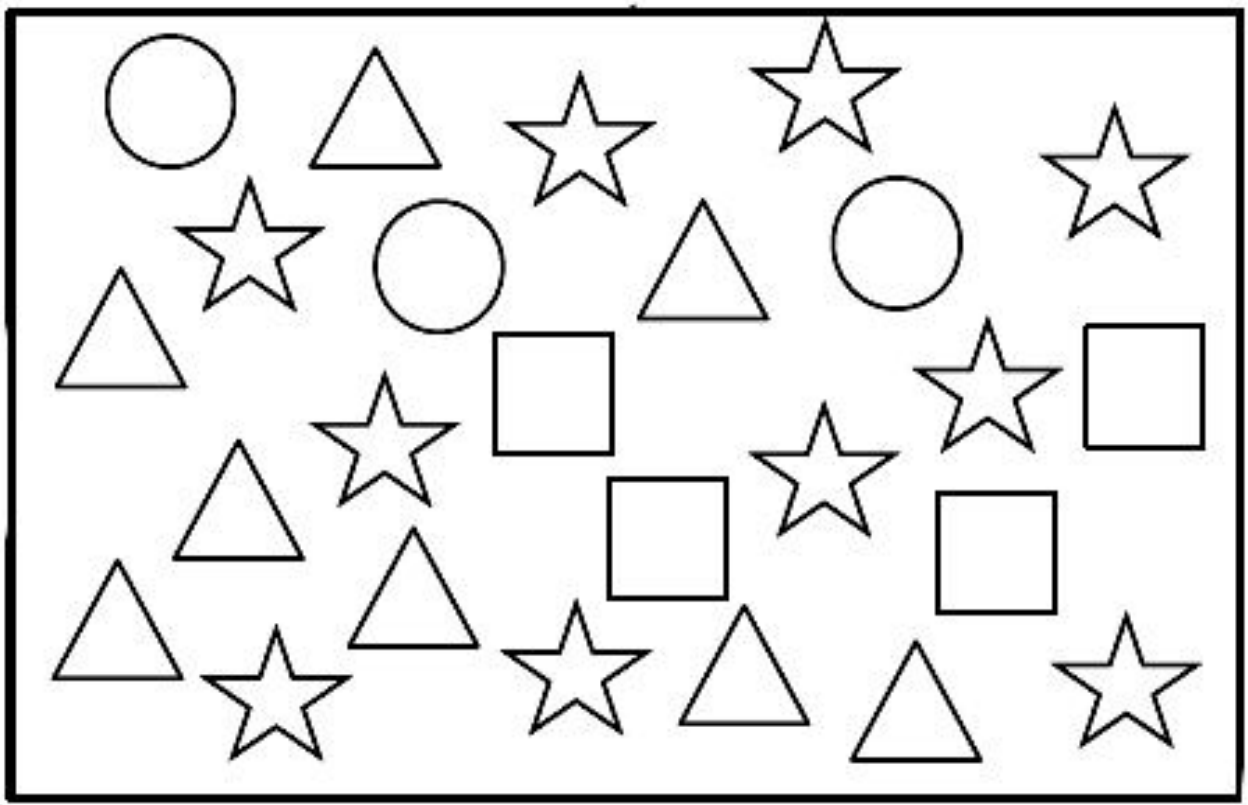

Count and graph. [3]

	1	2	3	4	5	6	7	8	9	10
△										
□										
○										
☆										

2.

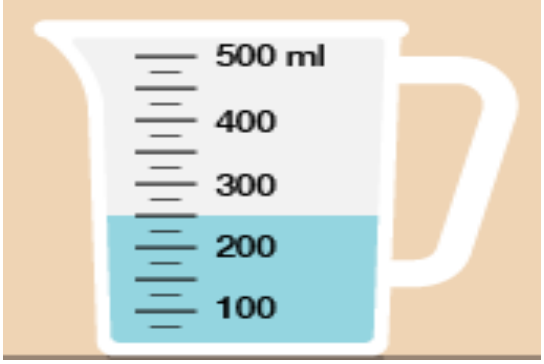

Write the capacity of the given jugs. [1]

Capacity = ... ml

3. Place the given numbers in the Carroll diagram. [3]

16 19 31 22

	Less than 20	Not less than 20
Even		
Not Even		

4.

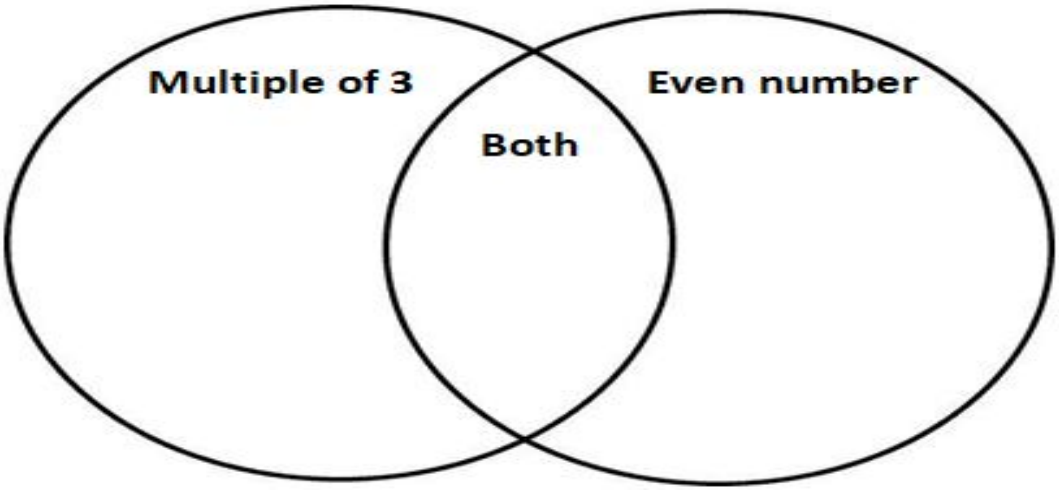

Place the given numbers in the Venn diagram. [4]

3 12 4 15

5.

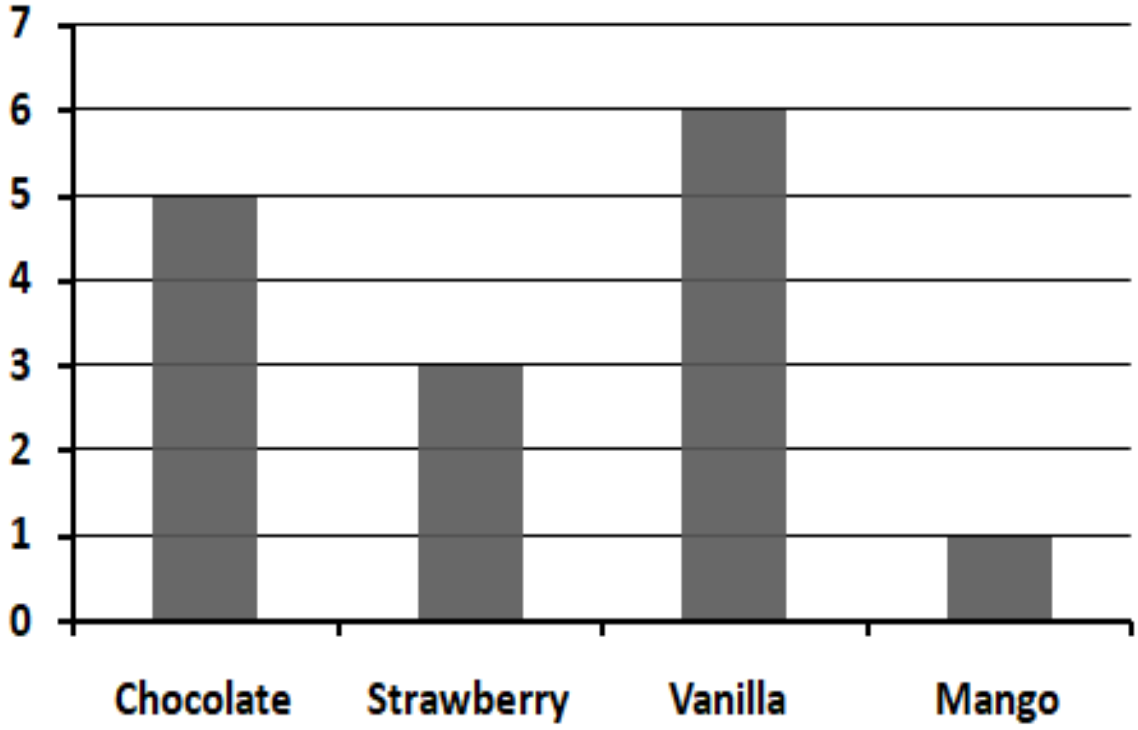

This Graph shows Favourite Ice- cream flavors of children. [4]

Study the graph and answer the Questions.

i) The most favourite Ice – Cream is .....

ii) The Least favourite Ice – cream is .....

iii) How many votes did Chocolate get .....

iv) How many less votes did mango get than Strawberry?

.....