SEEDLING THE WORLD SCHOOL

Consolidated Practice Worksheet No. 1 answer key (2019-20)

Name: _____Grade: IV Roll No:_____ Date: _____

1.

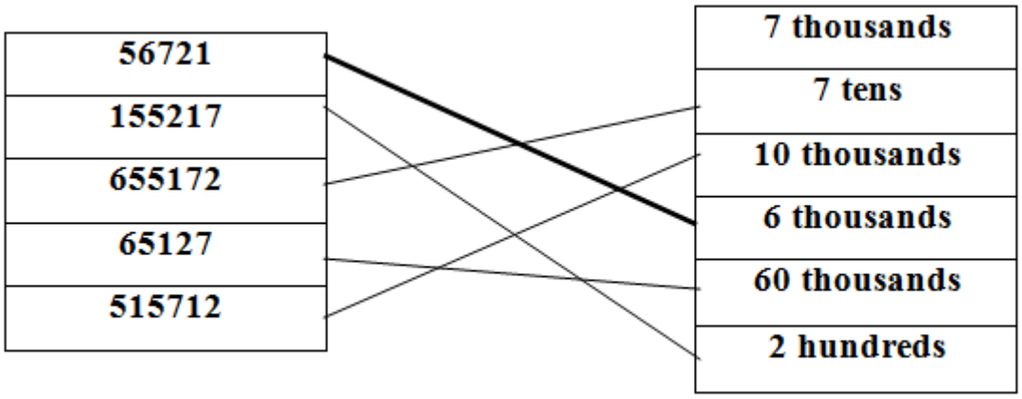

Join the numbers with the correct digit value. One has been done for you.

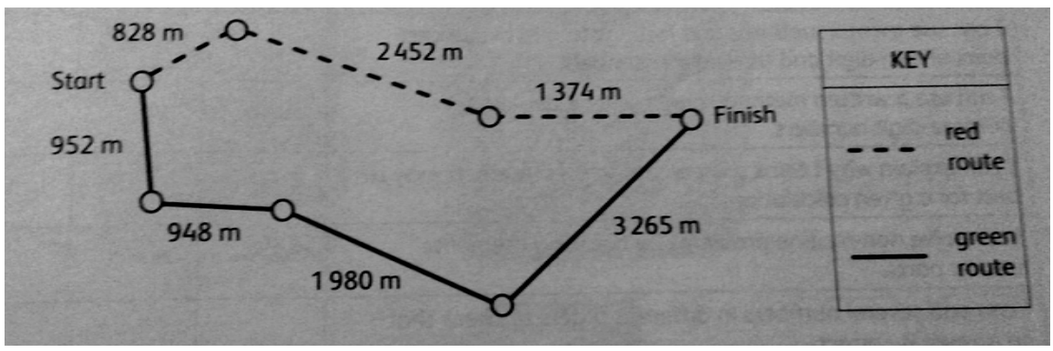

2 Tourists can choose to go on either the red route or the green route for a sightseeing tour around a city. Each route is split into shorter parts.

How long is the red route? 4654 m

How long is the green route? 7145 m

What is the difference between the lengths of two routes? 2491 m

3. **Sort the numbers in the box and put them into circles with correct heading.**

One number has been done for you.

557	81	234
168	395	180
186	100	45
72	1000	147
900	540	500

Multiple of 2 but not a multiple of 10

234 168

72 186

Multiple of 5 but not a multiple of 10

395 45

Multiple of 10 but not a multiple of 100

180 540

Not a multiple of 2, 5 or 10

557 81

147

Which numbers are left? 100 1000 900 500

4. **A container holds 924 grams of rice. The rice is shared equally between smaller bags. What mass of rice is in each bag?**

924 grams shared equally between:				
Bags	**3 bags**	**4 bags**	**6 bags**	**7 bags**
Mass of rice in each bag (grams)	**308 grams**	**231 grams**	**154 grams**	**132 grams**

5. **Write the temperatures in order from lowest to highest.**

-1°C	3°C	-13°C	7°C	-6°C

Lowest **- 13°C, -6°C, -1°C, 3°C, 7°C** **highest**

Calculate the difference between the lowest and highest temperatures.

20°C

The difference between two temperatures is 5° .

What are those two temperatures ? -6°C and -1 °C

6. Arrange the numbers in the diagram so that the total of the shaded squares and the total of each diagonal of four squares is 20.

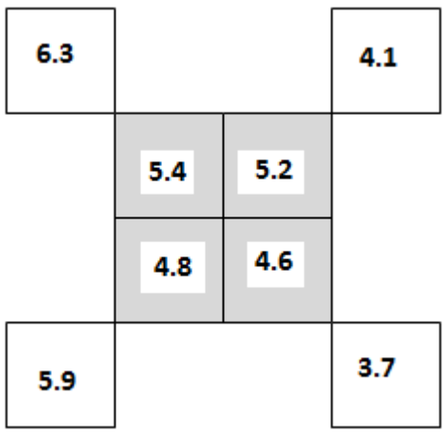

other answers also possible.

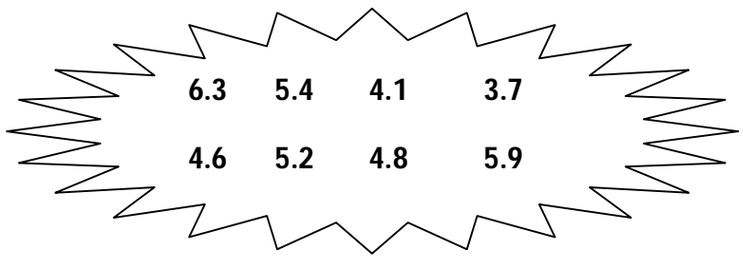

7. Use rounding and adjusting to complete these calculations.
Show your working.

19×6 = $20 \times 6 = 120$
$- \; 1 \times 6 = 6$
$19 \times 6 = 114$ = **114**

12×19 = $20 \times 12 = 240$
$- \; 1 \times 12 = 12$
$19 \times 12 = 228$ = **228**

21×8 = $20 \times 8 = 160$
$+ \; 1 \times 8 = 8$
$21 \times 8 = 168$ = **168**

8. Complete the table of mixed numbers and improper fraction equivalents.

Mixed number	**1 –**	**1 –**	**1 –**	**1 –**	**2 –**
Improper fraction	**–**	**–**	**–**	**—**	**—**

9.

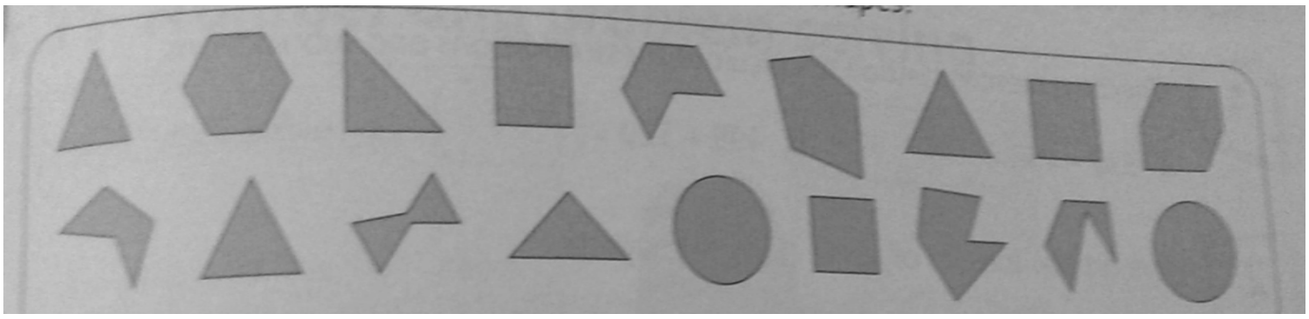

What proportion of the whole group is each of these shapes?

	Triangles	**Hexagons**	**Circles**	**More than 4 sides**	**Squares**	**Not squares**
Proportion	**—**	**— = –**	**— = –**	**— = –**	**— = –**	**— = –**

10. Work out the amounts.

20% of 120 = 24

– of 90 = 36

75% of 400 = 300

– of 28 = 12

SEEDLING THE WORLD SCHOOL

Consolidated Practice Worksheet No. 2 answer key (2019-20)

Name: _____Grade:____IV____ Roll No:_____ Date: _____

1. Sally is using a calculation to find perimeters of different regular shapes.

Fill in the missing information.

Formula (side length ×number of sides)	**7cm ×6**	**9cm ×4**	**12cm ×8**	**15cm ×5**
Name of regular shape	**Hexagon**	**Square/ rhombus**	**octagon**	**Pentagon**
Length of perimeter (cm)	**42cm**	**36cm**	**96cm**	**75 cm**

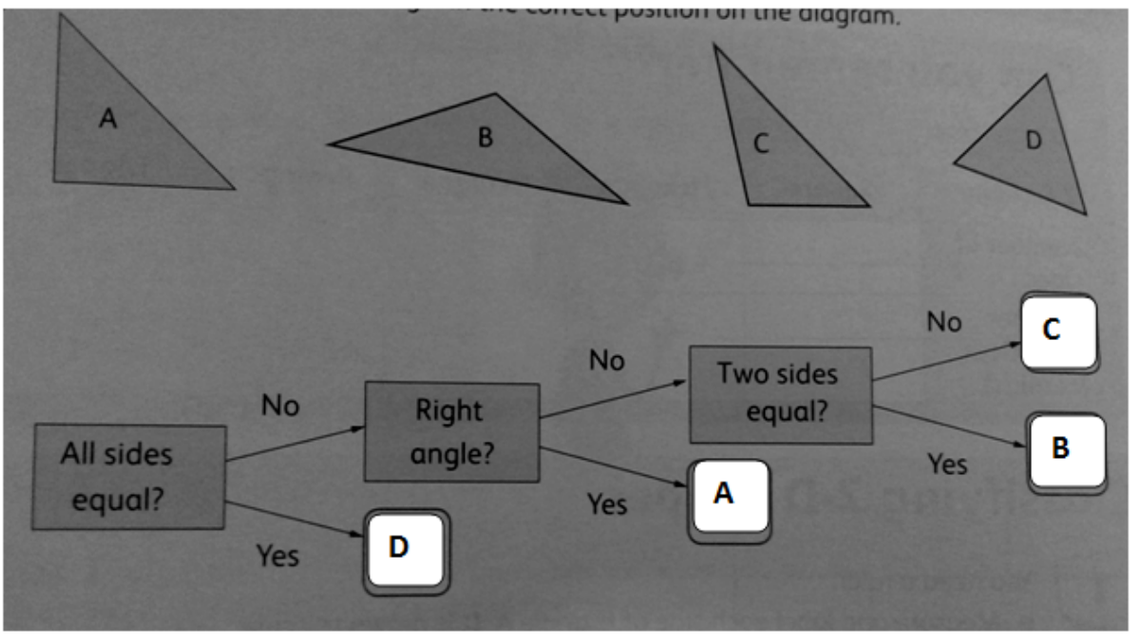

2 Write the letter of each triangle in the correct position on the diagram.

3.

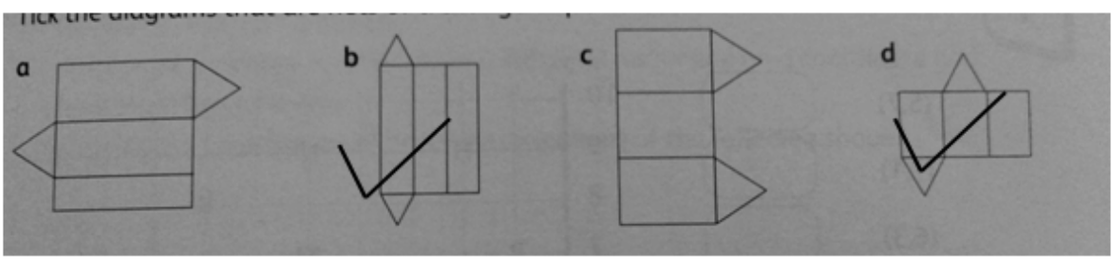

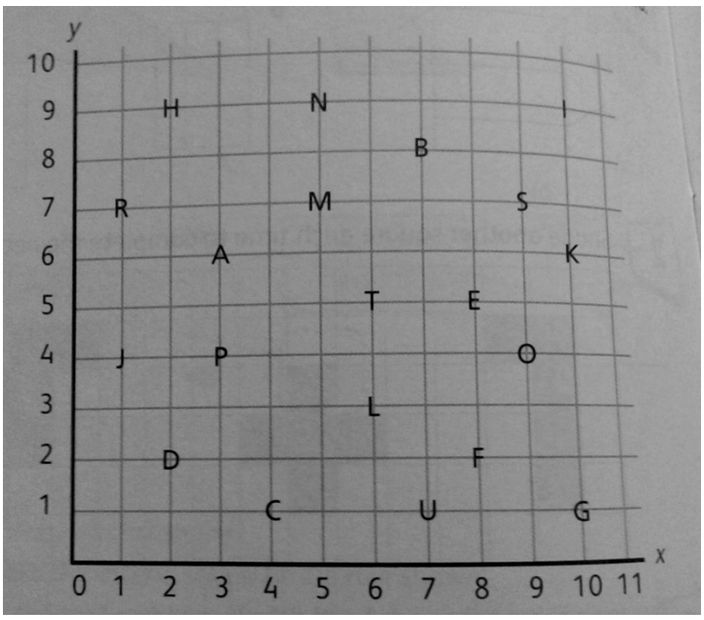

Tick the diagrams that are nets of a triangular prism.

4. Write the letters you find at each of these coordinates to make a mathematical word.

(5 , 7) M

(7 , 1) U

(6 , 3) L

(6 , 5) T

(10 , 9) I

(3 , 4) P

(6 , 3) L

(8 , 5) Y

The mathematical word is <u>MULTIPLY</u>

5.

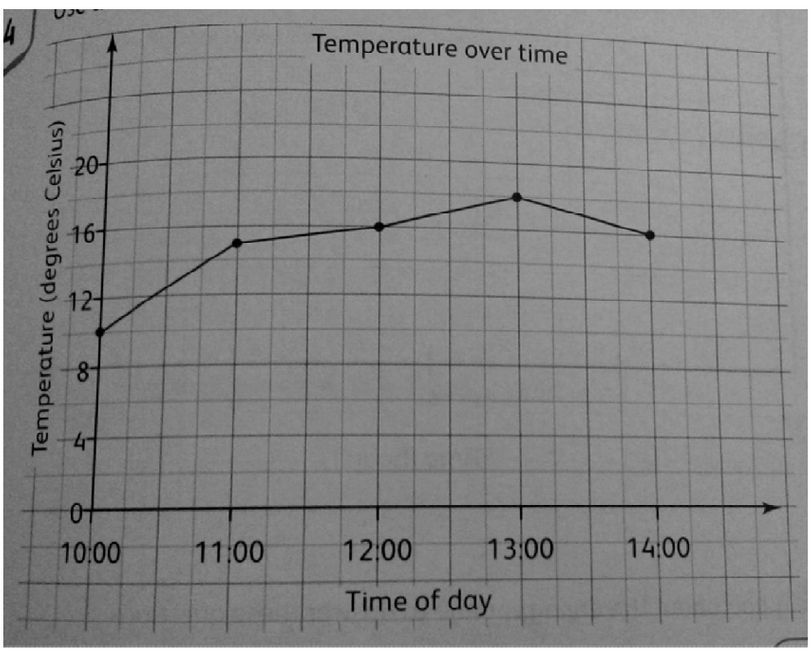

Use the line graph to answer the questions.

a) How much higher is the temperature at 14: 00 than at 10:00?

<u>6°C</u>

b) Complete the table to show the temperature at these times.

Time	10:15	11:00	12:30	13:00	13:30
Temperature (°C)	11°C	15°C	17°C	18°C	17°C

c) At what time approximately does the temperature reach 14°C ? <u>10:45</u>

6.

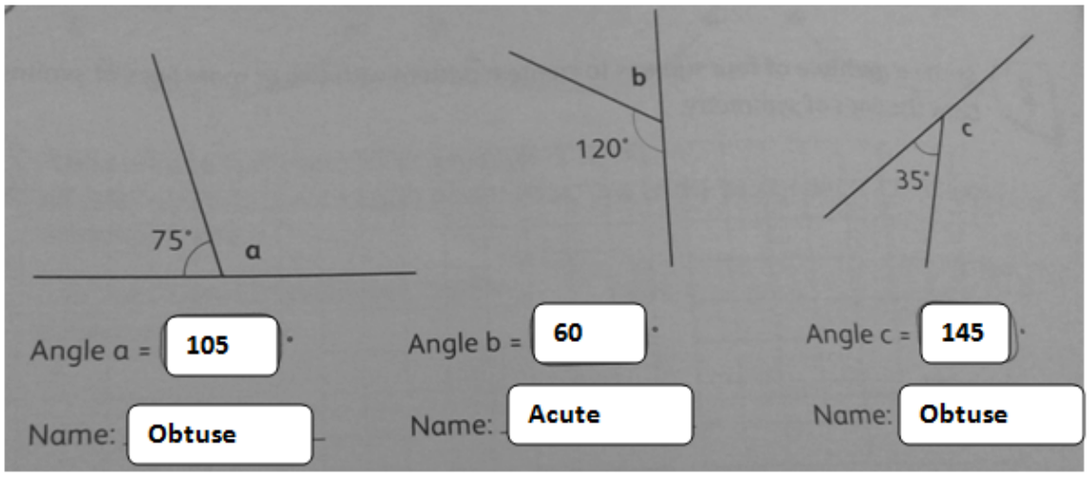

Calculate and name the missing angle as 'acute' or 'obtuse'

Do not use a protractor.

7. Bhumit has six boxes with a different object hidden in each one.

He asks Oliver to choose one box. Oliver picks a box without looking inside it.

Object	A	B	C	D	E	F
Mass	100 g	0.25 kg	0.5 kg	150 g	200 g	400 g

Fill in the blanks using impossible, unlikely, likely, even chance or certain.

a) Probability of picking a mass that is lighter than 100 g is <u>impossible</u>

b) Probability of picking a mass that is a multiple of 100 g is <u>likely</u>

c) Probability of picking a mass that is a multiple of 50 g is <u>certain</u>

d) There is <u>even chance</u> of picking a mass less than 225 g